The University of Mumbai B.Ed. (Two Years CBCS)Examination Final year (Sem-III) Academic Year 2020-2021 MCQ Model Test Paper

Fill up all the details carefully and accurately.
Keep your hall ticket ready for the reference.
*Required

1. Email address *

2. Examination Date *

Example: 7 January 2019

3. Program Name *

Mark only one oval.

- B.Ed. Two Years (CBCS)

4. Examination Centre Code *

Mark only one oval.

- Andheri (3)

5. College Examination Code *

Mark only one oval.

- 791

6. Programme Code *

Mark only one oval.

- 4E00144

7. Year/ Semester *

Mark only one oval.

- 2019 - 2020 - Semester - IV

8. Name of the Student *

9. Roll No: *

10. PRN No. *

11. Seat Number: *

12. Course Name *

Mark only one oval.

- Core Course

13. Answering Medium *

Mark only one oval.

- English
- Hindi
- Marathi

14. Physically Challenged *

Mark only one oval.

- Yes
- No

Instructions

All Questions are compulsory.
Each MCQ carries 1 Mark.
Time duration of 10 questions is 10 minutes.

15. 1. Mr. Rodrick in his classroom observes that Ramesh does not show interest in learning. What type of assessment is it? *

Mark only one oval.

- Formative assessment
- Summative assessment
- Placement assessment
- Diagnostic assessment

16. 2. External assessments are _____ in nature *

Mark only one oval.

- Formative
- Summative
- Selective
- objective

17. 3.Mrs. Desouza always suggests HODs to determine the learning style of the students enrolled for the new course. Which type of assessment is she referring to: *

Mark only one oval.

- Formative assessment
- Summative assessment
- Placement assessment
- Diagnostic assessment

18. 4. Appreciation of poem means to _____ and _____ a poem *

Mark only one oval.

- Evaluate and analyse
- Comprehend and write
- Analyse and listen
- Evaluate and write

19. 5. Identify the correct procedure of using the generalization based teaching learning strategy I.Concept clarification II.Find relationship between the concepts or sets of data III.Organization of data in a definite order IV.Verification of generalization V.Formulation of the generalization *

Mark only one oval.

- A I,III,II,V,IV
- B. I, II,III,IV,V
- C. II,III,V,IV,I
- D. III,V, IV, II, I

20. 6. Consider the following statements i. Carbon dioxide is one of the greenhouse gases. ii. An increase in the Carbon dioxide content in the atmosphere would cause more heat to be retained by the atmosphere and lead to global warming. Which of the statement/s given above is/are true? *

Mark only one oval.

- Statement i is true
- Statement ii is true
- Both i and ii are true
- Neither i and ii

21. 7.The steps of the lecture demonstration method are; a) planning and presentation b)Introduction of the lesson c) blackboard work d)presentation of subject matter e) experimentation *

Mark only one oval.

- a,b,d,c,f,e
- b,c,e,f,a,d
- b,a,e,d,c,f
- b,e,a,c,d,f

22. 8. Global Citizenship, Entrepreneurship, Consumerism are; *

Mark only one oval.

- a. The morals Values
- b. The values of Society
- c. The Morals of teaching
- d. The values of teaching economics

23. 9.Match the definition in column A to the term in column B *

Mark only one oval per row.

	a. problem and solution	b. Compare and contrast	c.Cause and effect
An action and its results are discussed			
A difficulty is described and an answer is offered			
Differences and similarities of two or more things are discussed			

24. 10. During the British period who for the first time suggested Vernacular languages, as a medium of instruction, at the primary stage, and English at the higher stage? *

Mark only one oval.

- a. Macaulay's minutes
- b. Wood's Despatch
- c. Hunter commission
- d. Simon commission

This content is neither created nor endorsed by Google.

Google Forms